Revision spots

Dr .Ndede.

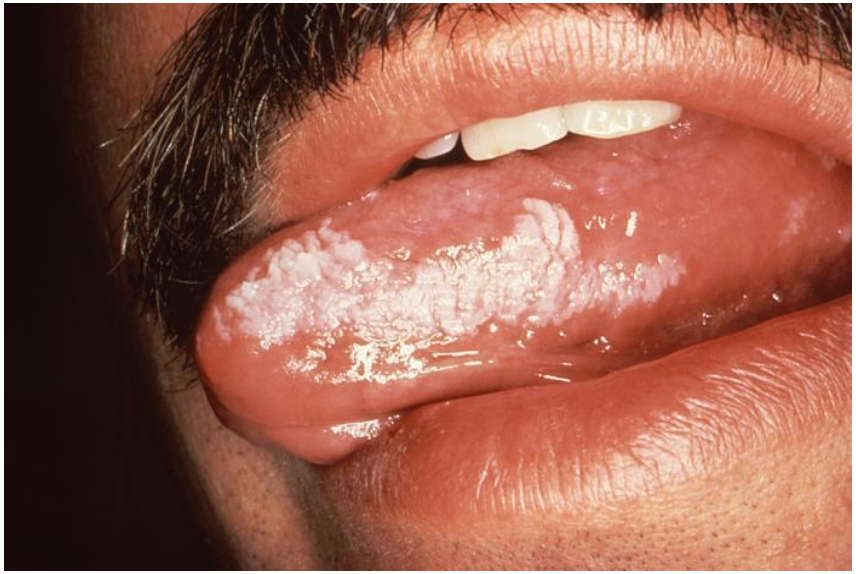

A patient presents with the lesion shown. The lesions could not be scrapped off the tongue by a wooden spatula. Choose the false statement

A) HIV status of patient is important contributor
B) Aetiological virus is epstein barr virus
C) Specific treatment is usually not indicated
D) It represents a premalignant lesion for SCC of the tongue

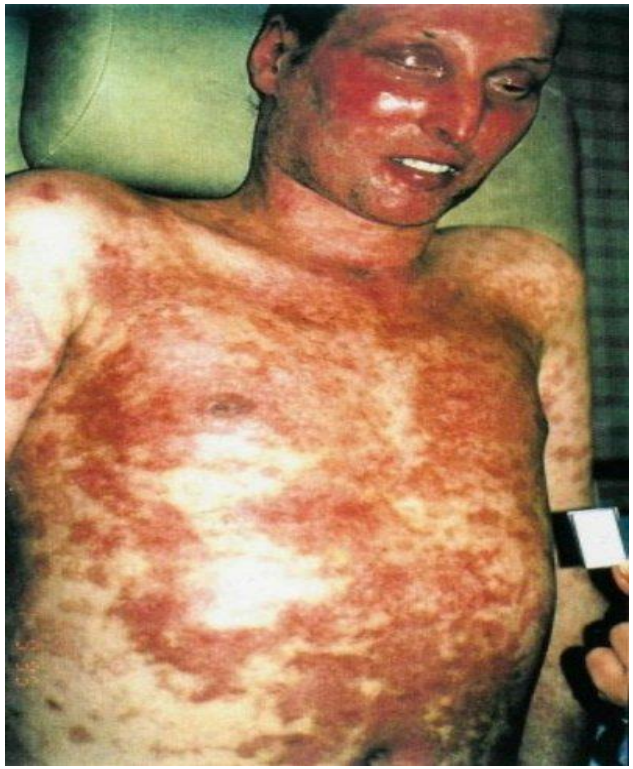

A known HIV patient presents with above skin lesions a few weeks after initiation of 2nd line HAART. He has had a HB of 6g/dl and is known to have CKD. Which of the following is the most likely culprit drug

A) nevirapine
B) Ritonavir
C) AZT
D) Efavirenz
E) Abacavir

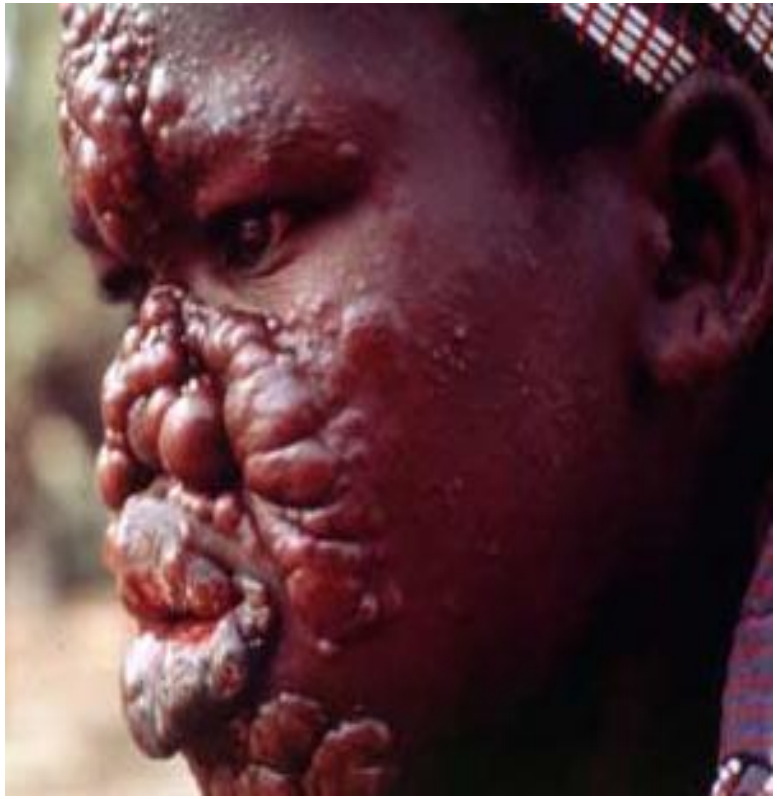

Choose the correct statement(s)

a) This is tuberculoid leprosy
b) Lesions are multibacillary
c) Lepromin skin test would be negative
d) Treatment of choice includes rifampin
e) Dapsone is contraindicated in this subset of patients

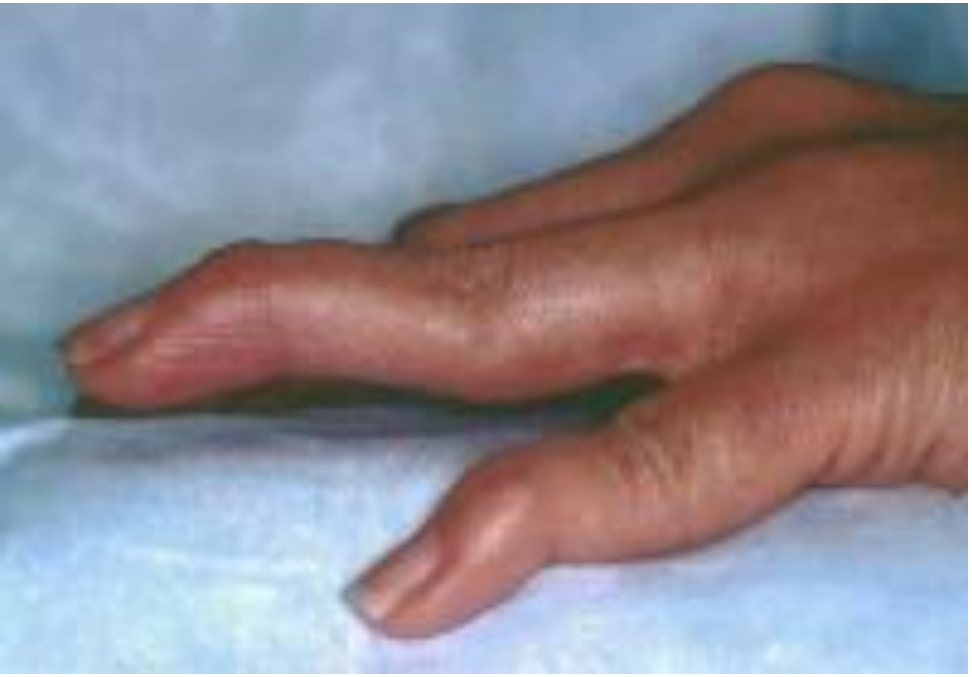

The deformity shown is described as

a) Boutonnaire
b) Swan neck
c) Bouchard nodes
d) Herbedeen nodes

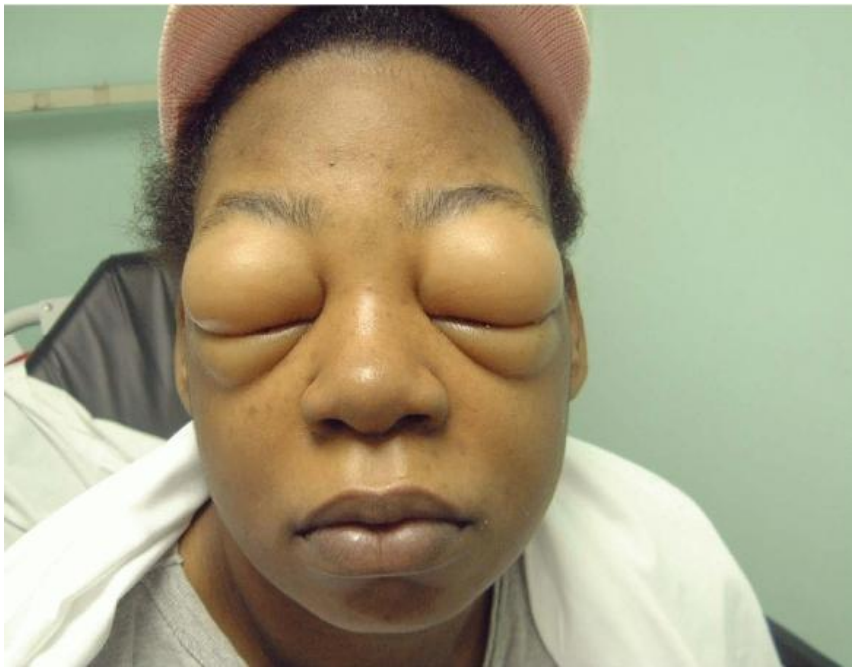

The next single most important test in this patient would be

A) 24 hour urine protein
B) Renal ultrasound
C) Complement C3 levels
D) Urine red cell casts
E) UECs

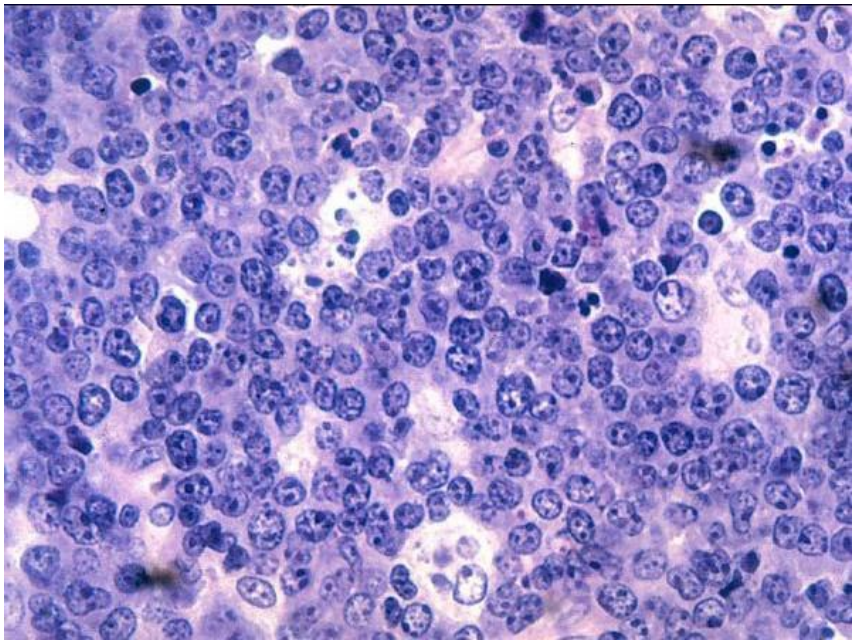

The BMA film was described as starry sky appearance. The diagnosis is

A) Burkitts lymphoma
B) Hodgkins lymphoma
C) Non hodgkins lymphoma
D) MDS

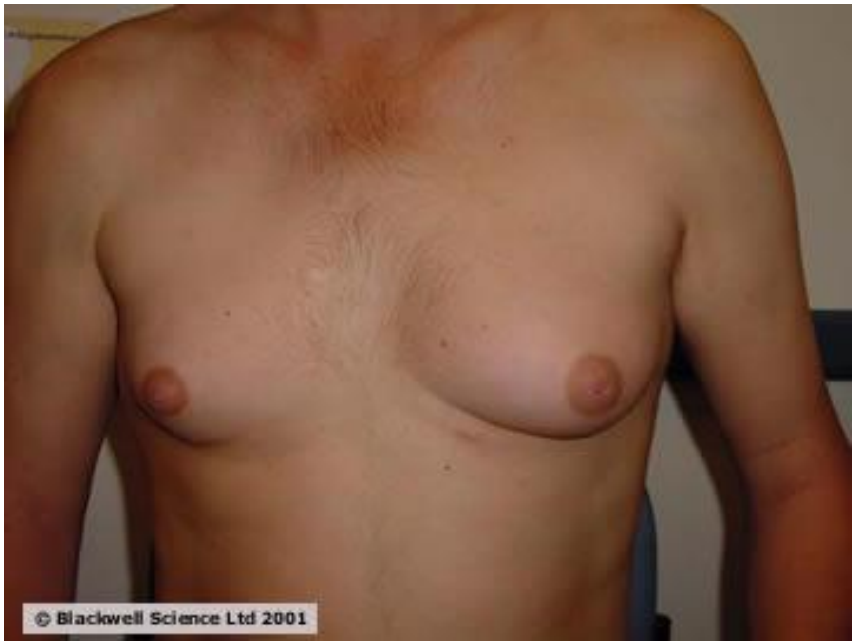

The most likely chronic disease in this patient is

a) COPD
b) CKD
c) LIVER CIRRHOSIS
d) CCF

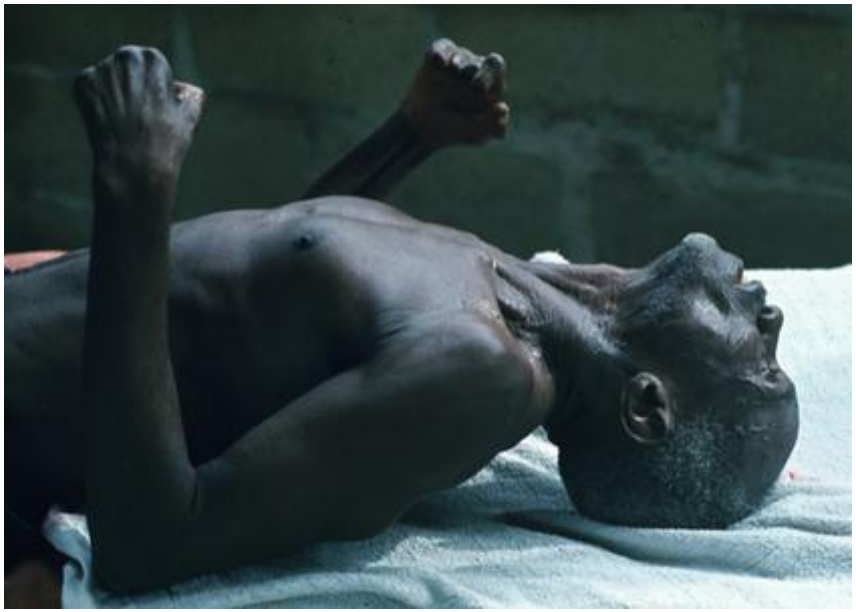

A patient who has a recent cut wound on the foot presented as shown

a) A vaccine is curative at this stage
b) Patients requires aggressive antibiotic treatment
c) Disease is mediated by a toxin called tetanolysin
d) The toxin largely affects GABAergic neurons
e) Areas close to the wound are least affected

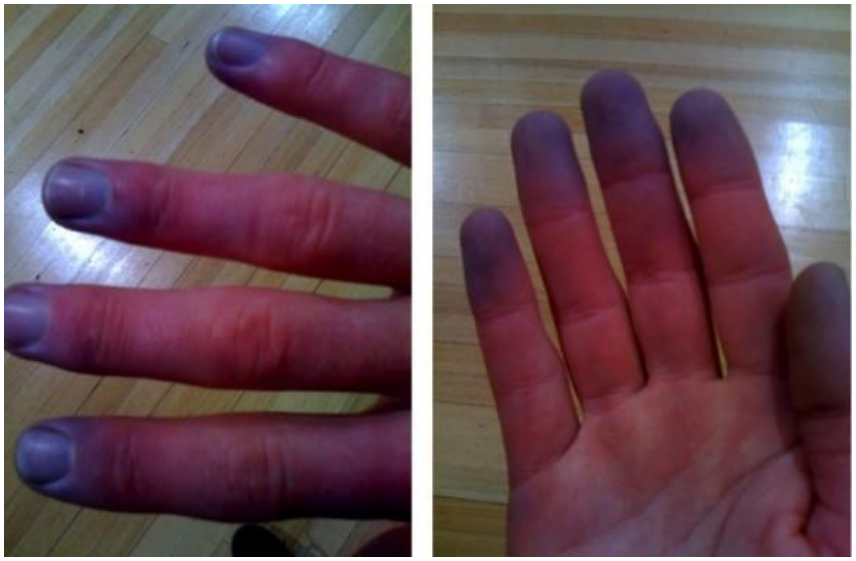

Condition(s) likely to present with the feature shown

A) SLE
B) Scleroderma
C) Buergers disease
D) Diabetes mellitus
E) All the above

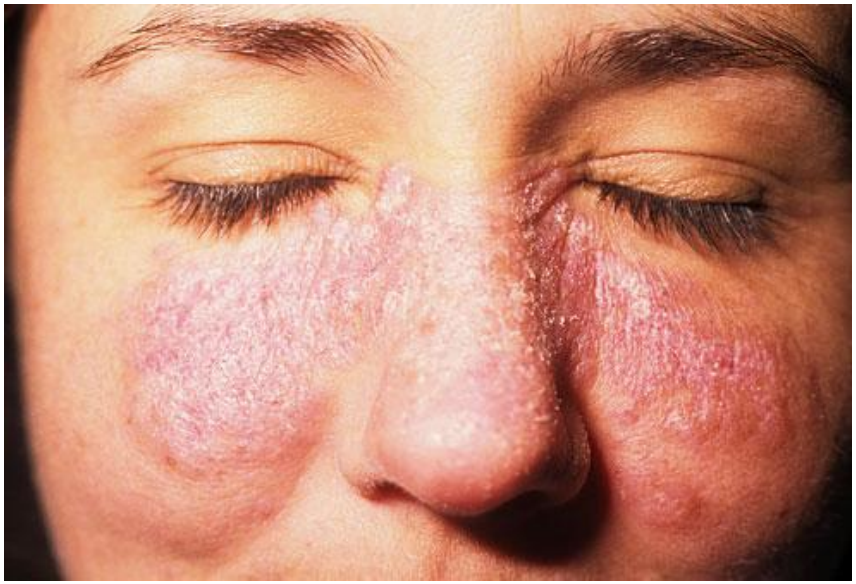

The most sensitive test for the condition shown would be

a) Anti ds DNA
b) ANA
c) Anti sm antibodies
d) ANCA

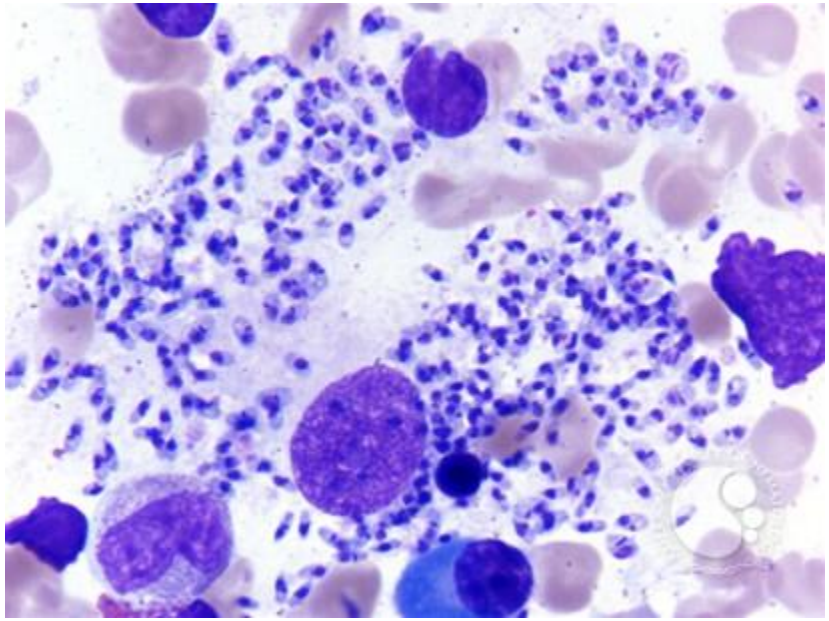

Choose the most sensitive diagnostic test in this protozoal disease

A) PBF
B) BMA
C) Liver biopsy
D) Splenic aspirate

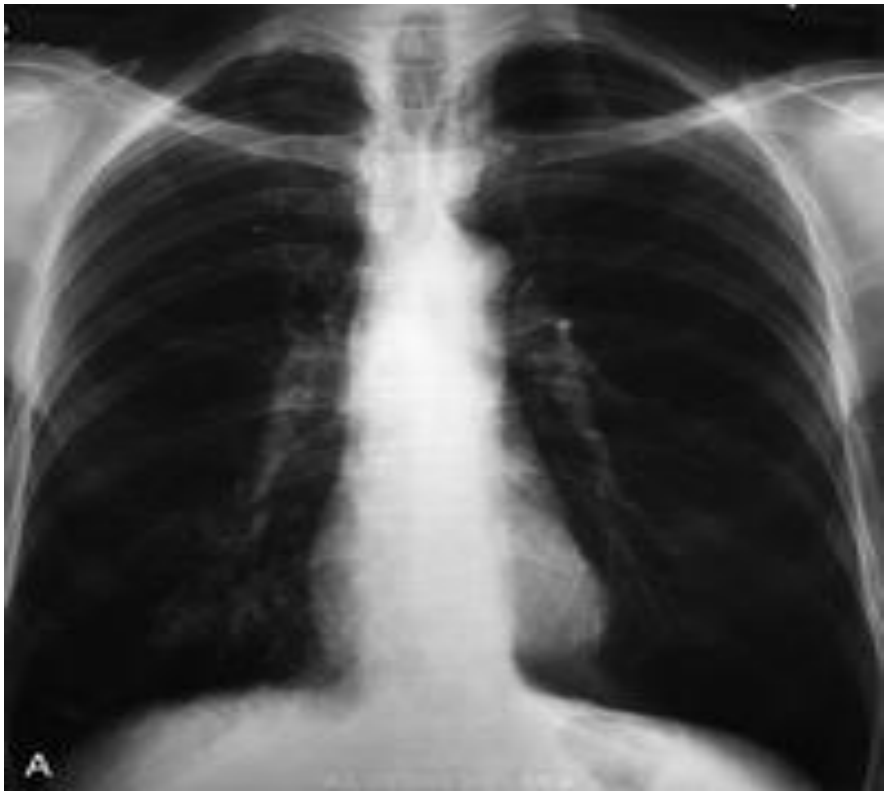

Concerning the radiograph shown all are true except

a) Smoking is a major risk factor
b) Asthma is a differential diagnosis
c) Spirometry shows reduced total lung capacity
d) FEV1/FVC ratio less than 80%

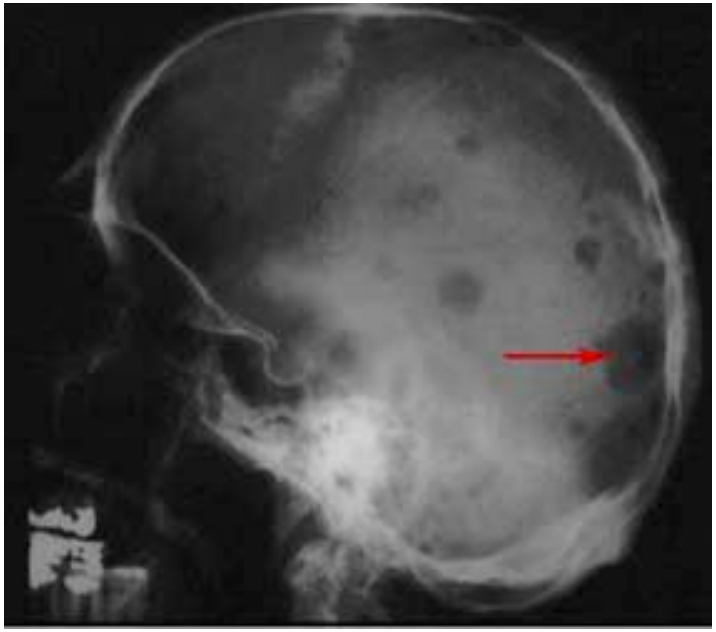

The next most important test to make a diagnosis would be

a) Pelvic Xray
b) Serum protein electrophoresis
c) Bone marrow aspiration cytology
d) Urine protein electrophoresis

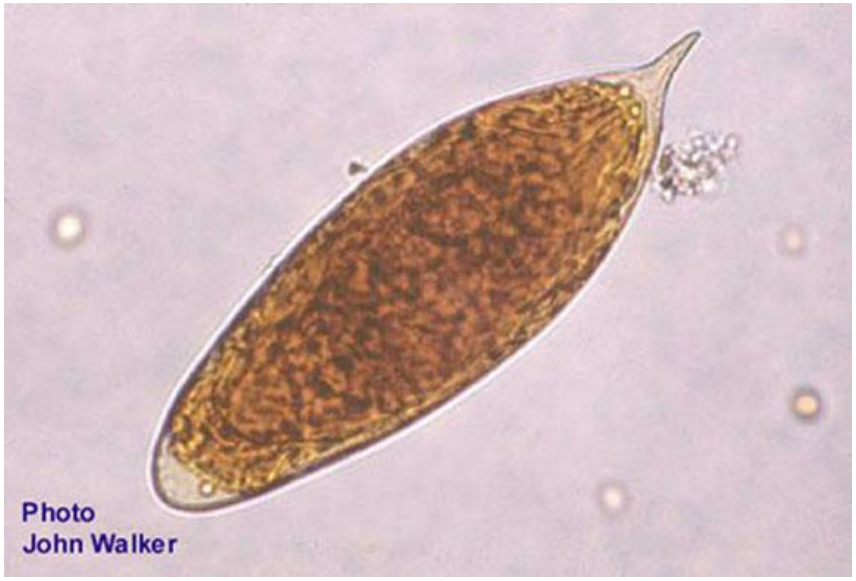

Infection by the parasite whose ova is shown

a) Associated with SCC of the bladder
b) Adult lives in the mesenteric plexus
c) Biomphalaria snail is the intermediate host
d) Drug of choice is sodium stibogluconate

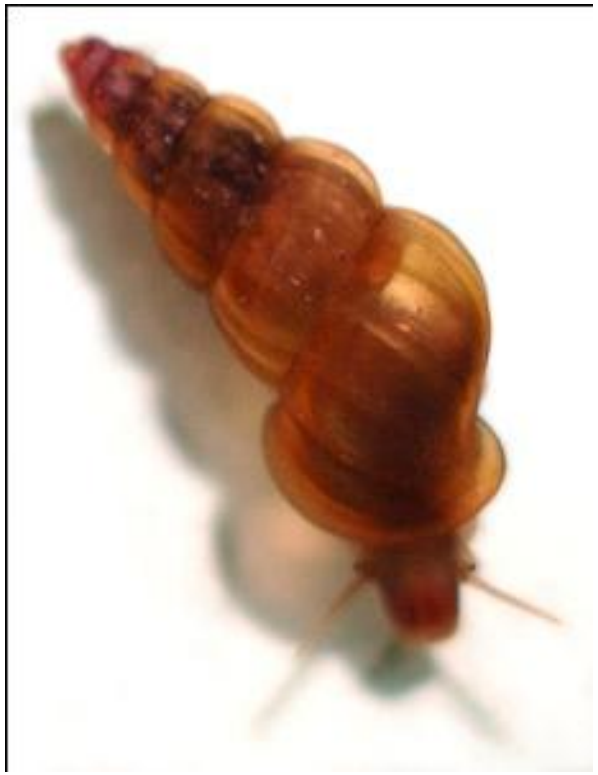

Snail shown is intermediate host for

a) S japonicum
b) S. hematobium
c) S. mekongi
d) S. Mansoni

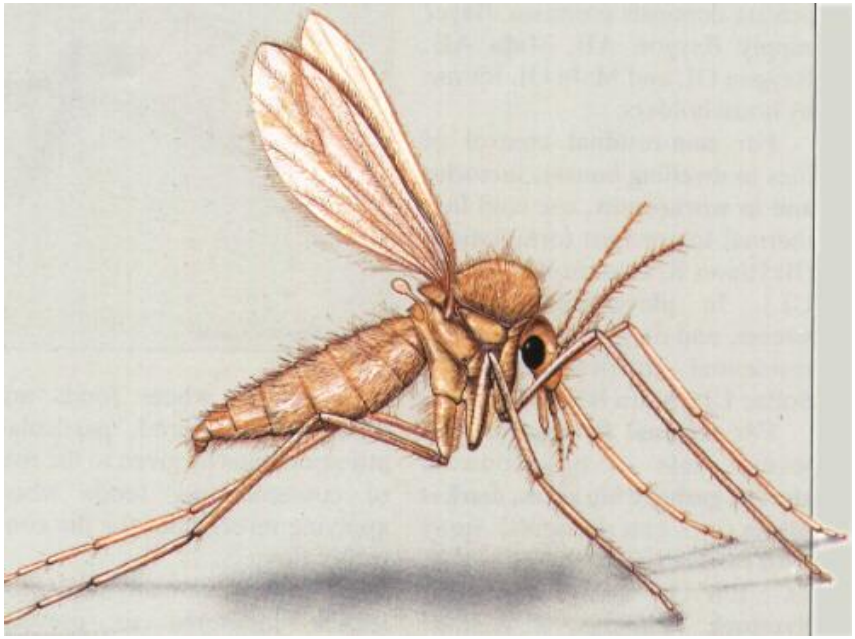

Vector for

a) Trypanosoma cruzi
b) Trypanosoma brucei
c) Leshmania donovani
d) Malaria

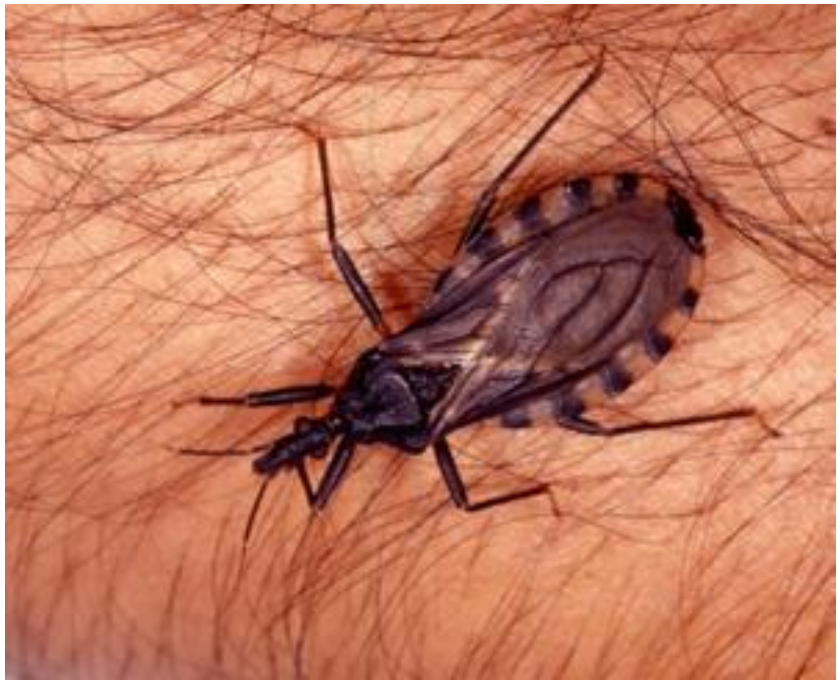

Disease caused by the parasite transmitted by this vector causes complications in which of the following three sets of organs

a) brain, colon, heart
b) Heart, stomach, liver
c) Liver, spleen, bone marrow
d) Colon, esophagus, heart

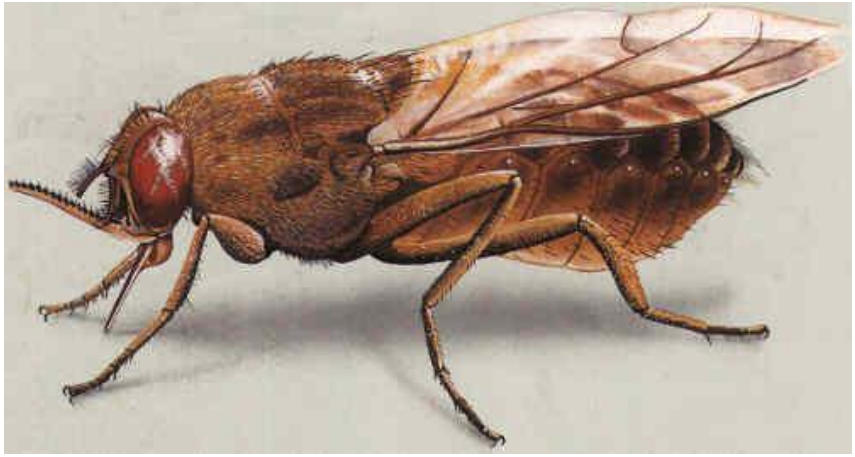

Which is not a drug used to treat the disease caused by this vector

a) Melasorprol
b) DEC
c) Suramin
d) Eflornithine

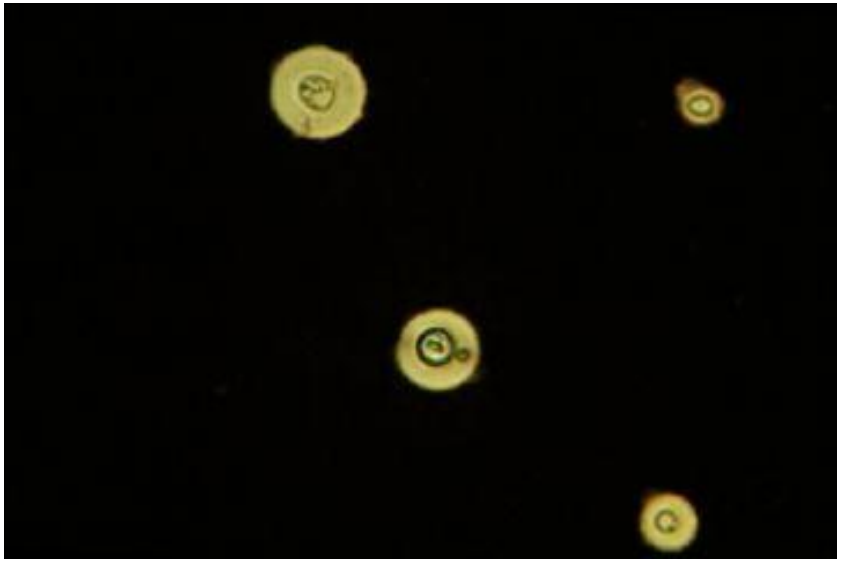

Concerning the organism shown which was isolated from csf of a HIV patient

a) CD 4 count is above 500
b) Living with a cat is a risk factor
c) Visual loss is common if left untreated
d) Organism infects the brain
e) Septrin is the prophylactic drug of choice

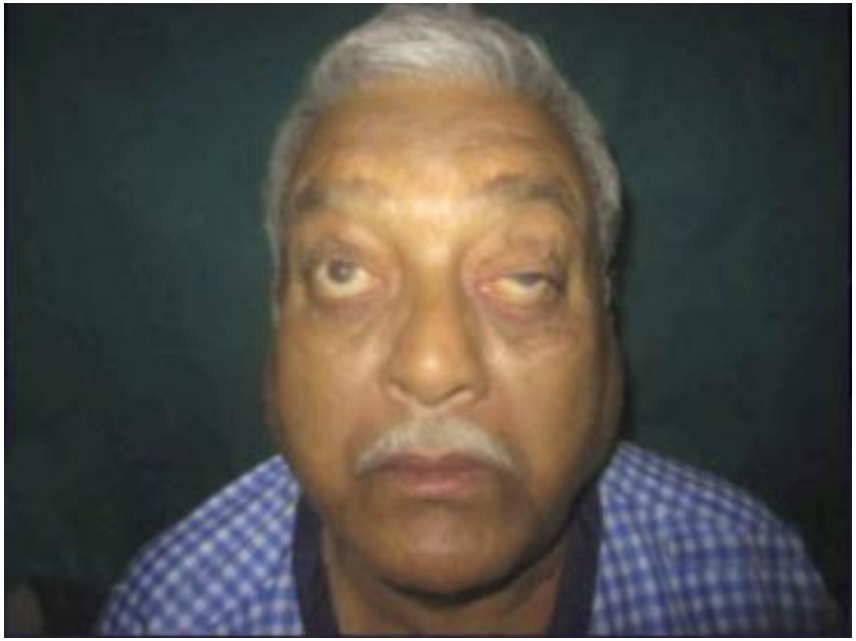

The cranial nerve involved is

a) Occulomotor
b) facial
c) Optic
d) Abducens